Mittens counting sheet

How many mittens can you see in each row? Color and count the mittens and circle the correct number below in each row.

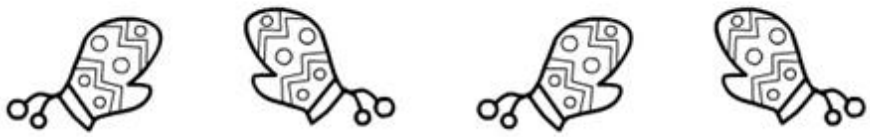

1 4 5 2 3

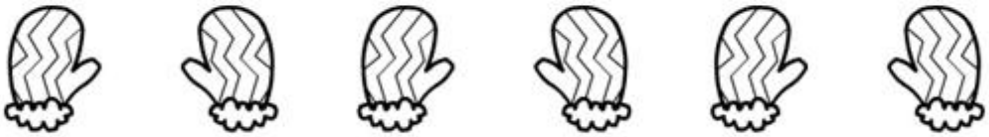

7 0 3 9 6

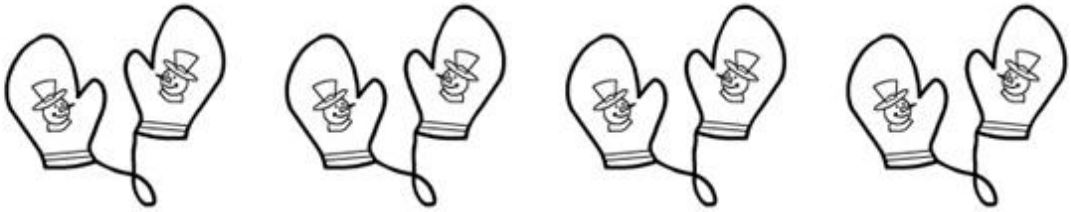

5 4 8 1 3

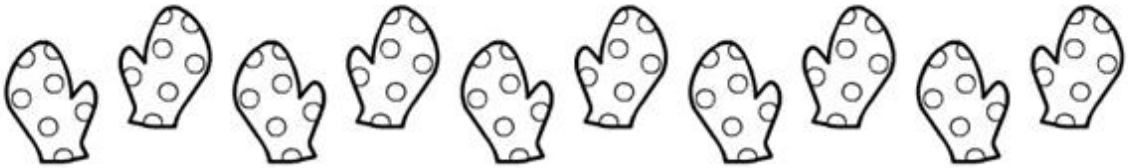

1 6 9 10 4

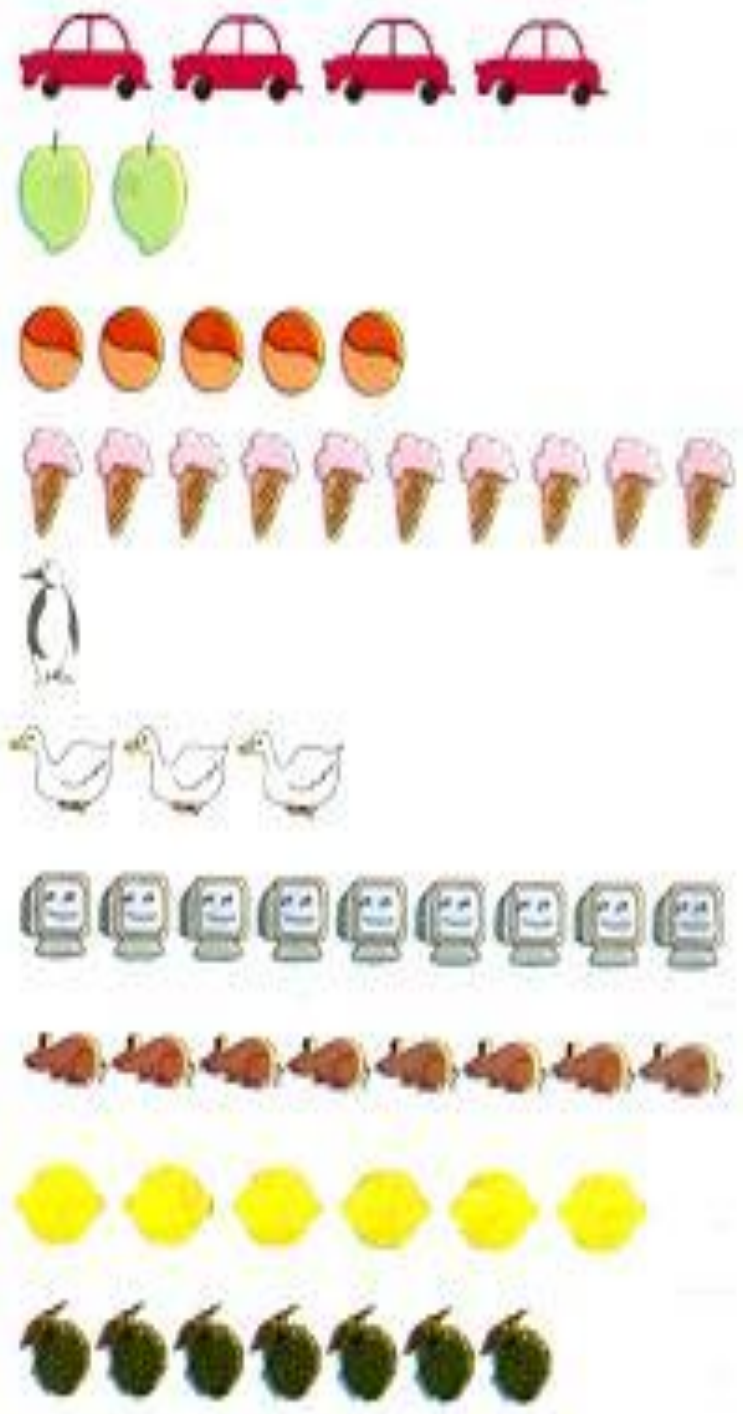

Match the numbers with these figures:

Example:

1

3

7

9

6

8

10

2

4

5