UTTAM SCHOOL FOR GIRLS
Grade : Nursery
Math Skill

Name:_____ **Date:_____**

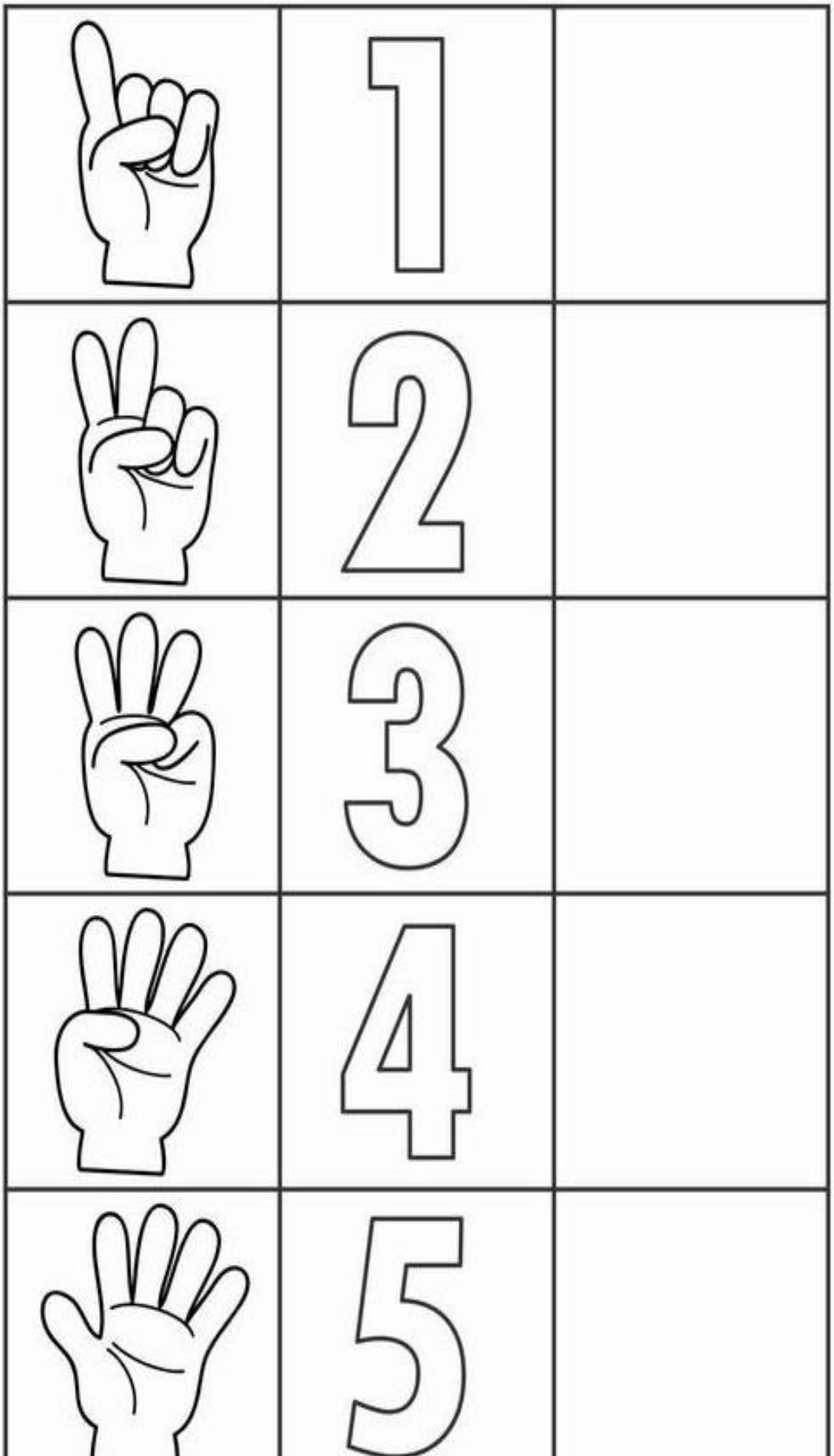

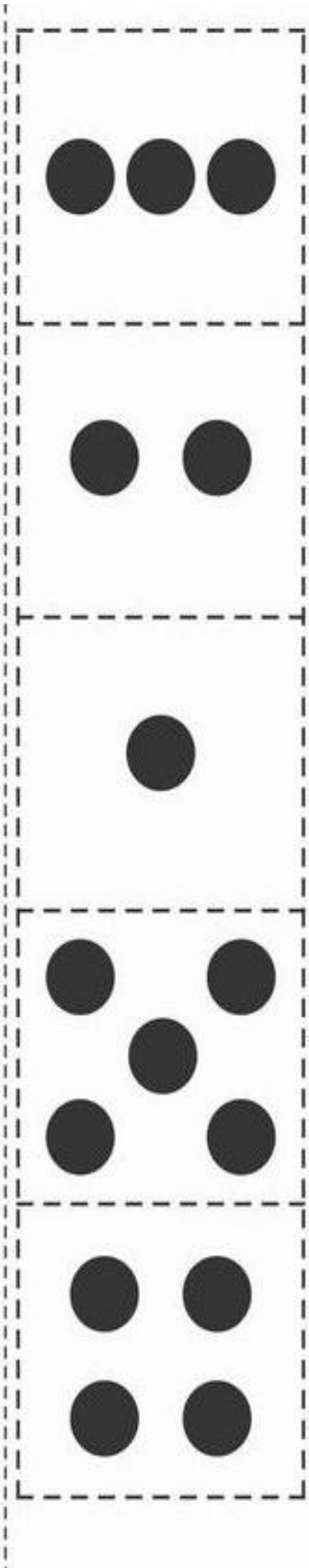

Count the dots on dominoes. Cut and paste the dot dominoes against the correct number.